Thakur Educational Trust's (Regd.)

THAKUR VIDYA MANDIR HIGH SCHOOL & JUNIOR COLLEGE

I Terminal Examination 2016-17

Subject : English

Std: V **MARKS: 80**

DATE - 26/09/2016 **Time : 2.hrs 45 mins**

QI A) Read the following passage and do the activities : (10)

1) State whether the following statements are true or false : (1)
   a) Marouckla threw Holena out in the freezing cold.
   b) Marouckla did all the work without a word of complaint.

Marouckla had to do all the housework, tidying up the cottage, cooking, washing, spinning, weaving and sewing. She liked work and she did it all without a word of complaint while Holena spent the time adorning herself and lazing about. Even then, Holena and her mother scolded and rated and abused Marouckla everyday. They envied her so much that one day, they decided to throw her out in the freezing cold to get rid of her.

"Go, Marouckla, and get me some violets from the forest. I want to wear them and to smell them ," said Holena.

" But my dear sister, it is impossible to find violets in the snow,"said poor Marouckla.

2) What work Marouckla had to do all the day long? (2)
3) "I want to wear them and smell them." (Who said to whom?) (1)
4) Find the following from the passage :
   a) The opposite of ' possible ' (1)
   b) The word used for - ' making something more beautiful ' (1)
   c) Any two verbs. (1)
   d) The past tense form of ' spend ' (1)
5) How do you help your parents at home ? (2)

B) Read the following passage and do the activities : (10)

1) Fill in the blanks : (1)
   a) The three brothers lived in a small _____.
   b) One day, their father's _____ visited the mother.

There were three brothers who lived in a small town. All three of them were honest, kind and hard working. The elder one ran a shop, the middle one was a priest and the youngest one had just finished his education. He had started taking up odd jobs to earn some money and to learn a trade. All three of them were fond of their mother. She had worked hard to bring up the three of them after the sudden death of their father.

One day, their father's friend visited the mother. He said, "Sister, you know that I have a prosperous business. But now I am getting old. And my only daughter is of a marriageable age. I am looking for a son-in-law who would be a good husband to my daughter and who would also handle my business well. I like all your sons. If you permit, I will marry my daughter to one of them but before that I have a plan."

He discussed the plan with her and she agreed quite readily.

2) What did the three brothers do? (2)
3) How many daughters did the businessman have? (1)
4) What was the businessman looking for? (1)
5) Frame your own sentence using the phrase - 'bring up '. (1)
6) Identify any four adjectives from the passage. (2)
7) What would you like to become when you grow up? Why? (2)

Q. II (A) Read the following passage and do the activities: (10)

1) Choose the correct alternative and rewrite the following sentences : (2)
   a) The bag that the writer carries home is _____.
      1) full of fish 2) empty 3) full of boots
2) The writer's friends ask him to give up fishing because they _____.
   a) think he is only wasting his time
   b) want him to try another sport

Fishing is my favourite sport. I often fish for hours without catching anything. But this does not worry me. Some fishermen are unlucky. Instead of catching fish they catch old boots and rubbish. I am even less lucky. I never catch anything, not even old boots. After having spent whole morning on the river, I always go home with an empty bag. " You must give up fishing !" my friends say, "It's a waste of time." But they do not realize one important thing. I am not interested in fishing but my interest is in sitting in a boat and doing nothing at all.

3) Name the sport mentioned in this passage. (1)
4) Why are some fishermen unlucky? (1)
5) Write the past tense form of – ' worry ' (1)
6) I am even less lucky. (Identify the subject) (1)
7) Find any two common nouns from the passage. (1)
8) They – (catches/catch) old boots and rubbish. (1)
   (Choose the correct word from the bracket)
9) Which is your favourite sport ? Write 3-4 sentences about it. (2)

Q. II (B) Read the following passage and do the activities : (10)

1) Write true or false : (2)
   a) We can chew food more efficiently with crooked teeth.
   b) Straight teeth look more attractive.

Humans are able to grow two sets of teeth. One set grows during the first few years of life. Then at about the age of six, children start to lose their first teeth and the second set of teeth grow in their place. Some children's second teeth come out crooked or outwards and their dentist may decide that they need a brace to help straighten them. It may be a strip of wire fastened round several teeth or metal plates to hold each tooth in place.

Straight teeth not only look more attractive but are more efficient at chewing food. So it is worth wearing the brace if the dentist gives it.

2) When do children start to lose their first teeth ? (1)
3) What do the dentist use to straighten the crooked teeth ? (1)
4) Some children's second teeth come out crooked. (1)
   (Underline the subject)
5) What is the doctor who takes care of your teeth called ? (1)
6) Give the opposite of – ' straight ' (1)
7) Write the singular form of - ' teeth ' (1)
8) How will you take care of your teeth ? Explain in 3 – 4 sentences. (2)

Q. III Do as directed: (10)

1) Health is wealth. (Underline the predicate)
2) Every school has _____ uniform. (Fill in the blank with ' a ' or ' an ')
3) _____ is a sunny day. (Fill in the blank with ' it's ' or ' its ')
4) Holi is a colourful festival. (Underline the uncountable noun)
5) wise (Write the abstract noun for the given adjective)
6) A _____ of lions was resting under a shady tree in the forest.
   (Fill in the blank with the collective noun)

7) landlord _____ (change the gender)
8) The waiter took the order from my brother.
(Rewrite the sentence changing the gender of the words underlined)
9) The goat jumped into the well.
(Underline the phrase)
10) The soldier fought like a lion in the battlefield. (Name the figure of speech)

Q IV A) Read the following extract of the poem and do the activities : (5)

1) Match the columns : (1)

A	B
a) strawberries grown in woodland vine	1) plump and juicy
b) strawberries grown in gardens	2) sour
	3) sweet

Strawberries that in gardens grow
Are plump and juicy fine,
But sweeter far as wise men know
Spring from the woodland vine.

No need for bowl or silver spoon,
Sugar or spice or cream,
Has the wild berry plucked in June
Beside the trickling streams.

2) Write all the rhyming words from the poem. (2)
3) What are the two different ways of eating strawberries ? (2)

Q. IV (B) Read the extract of the poem and do the activities : (5)

1) Complete the following : (2)

a) Filled with water clean and _____.

b) Singing sweetly their _____.

In our garden we have made
Such a pretty little pool,
Lined with pebbles neatly laid,
Filled with water clean and cool.

When the sun shines warm and high
Robins cluster round its brink,
Never one comes flying by
But will flutter down to drink.

Then they splash and splash and splash,
Spattering little showers bright
All around, till off they flash
Singing sweetly their delight.

2) Describe the pool. (2)
3) Find a word from the extract which means :
a) small, smooth stones found at the bottom of rivers (1)

Writing skills.

Q.V (A) Write a paragraph on any one of the following topics : **(5)**

1) My school
2) Importance of a good library in the school
3) Save water, save life

Q.V (B) Expansion of idea (Any one) **(5)**

1) Where there is a will, there is a way
2) All that glitters is not gold
3) Rome was not built in a day

Q.V (C) Write a letter to your mother, telling her how you are spending your holidays at your uncle's house. **(5)**

OR

Write a letter to your friend thanking him / her for a birthday gift.

Q.V (D) You are the monitor of your class. Write a notice about the 'Inter-house Quiz Competition' to be held in your school for the students of Class V. **(5)**

All the best

Thakur Educational Trust's (Regd.)

THAKUR VIDYA MANDIR HIGH SCHOOL & JUNIOR COLLEGE

I Terminal Re-examination 2016-17

Subject : English

Std: V **MARKS: 80**

DATE - 05/10/2016 **Time : 2.hrs 45 mins**

QI A) Read the following passage and do the activities : (10)

1) Fill in the blank : (1)

a) The _____were no longer afraid of me.

'At once, a hundred men climbed up on to my body and marched up to my mouth, carrying food. The bread was as small as bullets. So I ate two or three loaves at a time and cries of surprise rose from the Lilliputians that I should eat so quickly and so much. The Lilliputians were no longer afraid of me. They danced upon my body and ran and fro. I could have caught at least forty of them with my hands and thrown them down. But I remembered my promise to remain quiet. Indeed, I was surprised at their bravery for I must have seemed the greatest giant in the world.

Later, I was taken to the city where the king lived. A great cart was made by joining many carts. Nine hundred men worked for three hours to put me on to the cart which was drawn by fifteen hundred of the king's finest horses. The city was just half a mile away but the journey took almost a full day.'

2) How small was the bread? (1)

3) How was the great cart made? (1)

4) How far was the city? (1)

5) Give the opposite of : (1)

(i) quickly x _____ (ii) remembered x _____

6) Give the singular of : (1)

(i) loaves –

7) Make a sentence of your own using the following phrase - (1)

(i) as small as

8) What would you do if you get lost in a crowded place? (2)

B) Read the following passage and do the activities : (10)

1) Complete the following sentences : (1)

a) The famous national stadium in Delhi _____.

Although Hitler left the stadium before the match was over, he was impressed by Dhyan Chand's game. It is said that the German dicator had offered Dhyan Chand a higher salary and rank in the German army, if he agreed to play on behalf of Germany, but Dhyan Chand turned down the offer. After the celebrated victory in the Olympics, Hitler awarded a special gold medal to Dhyan Chand.

You may be aware that hockey is our national sport. Major Dhyan Chand's birthday, August 29 is celebrated as National Sports Day in India. The famous national stadium in Delhi is named after the great hero 'Dhyan Chand'. Who knows, perhaps one of you may carry the legacy of Dhyan Chand further win great glory for our country.

2) What did the German dictator offer to Dhyan Chand? (1)

3) Which is our National sport? (1)

4) Which day is celebrated as 'National Sports Day'? (1)

5) Write the '- ing' from of the verbs given : (2)

(i) celebrate (ii) impress

6) Write the synonyms of - (1)
(i) famous -
7) Underline the proper Nouns in the following sentence (1)
(i) Hitler awarded a special gold medal to Dhyan chand.
8) Which is our favourite sport ? Write about it in 2-3 sentences.

Q. II (A) Read the following passage and do the activities: (10)

2) State whether the following statements are 'True' or 'False' : (2)
(i) The Brahmin went out to beg daily.
(ii) He stored flour in a copper vessel.

There was a Brahmin living in a city. He was known for his miserliness. Every day, he would go out begging and save some corn flour people gave him as alms. He stored such flour in an earthen pot and when it was full he hung the pot to a peg above his bed so that he could keep an eye on it.

He returned home one day very tired and went to sleep and began dreaming; "This pot is full of flour and if there is a famine it would fetch me a very high price. With that money, I will buy two she goats that in course of time will become a big herd. I will sell them for a huge profit and buys cows with that money."

2) Where did the Brahmin lived? (1)
3) What did people give the Brahmin as alms? (1)
4) Why did the Brahmin hang the earthen pot above his bed? (1)
5) Pick out a collective noun from the passage. (1)
6) This pot is full of flour.
(Underline the countable noun and circle the uncountable noun) (1)
7) Pick out a collective noun from the passage. (1)
8) Write four sentences about a dream you had. (2)

Q. II (B) Read the following passage and do the activities : (10)

1) Fill in the blanks : (2)
a) Humans are able to grow _____ sets of teeth.
b) It is worth wearing the brace if _____ gives it.

Humans are able to grow two sets of teeth. One set grows during the first few years of life. Then at about the age of six, children start to lose their first teeth and the second set of teeth grow in their place. Some children's second teeth come out crooked or outwards and their dentist may decide that they need a brace to help straighten them. It may be a strip of wire fastened round several teeth or metal plates to hold each tooth in place.

Straight teeth not only look more attractive but are more efficient at chewing food. So it is worth wearing the brace if the dentist gives it.

2) How does the second teeth of some children come out to be ? (1)
3) What do the dentist use to straighten the crooked teeth ? (1)
4) Some children's second teeth come out crooked. (1)
(Underline the predicate)
5) What is the benefit of having straight teeth ? (1)
6) Give the opposite of – ' crooked ' (1)
7) Write the plural form of - ' tooth ' (1)
8) How will you take care of your teeth ? Explain in 3 – 4 sentences. (2)

Q. III Do as directed: (10)

1) She searched for her pet dog far and wide. (Underline the phrase)
2) The house on the hill was guarded by a dog. (Underline the predicate)
3) Shivaji was a lion in the battle. (Identify the figure of speech)

4) I saw _____ one-rupee coin buying on the road.
(Fill in the blank with suitable article)
5) light - (make a compound word using the given word)
6) Write the adjective form of :
(i) rain -
7) _____ the tenth of December. (Fill in the blanks write 'its' or 'it's')
8) My landlord is a bachelor.
(Rewrite the sentence changing the gender of the words underlined)
9) Write the plural of – ditch
10) The Qazi heard his _____ patiently. (Fill in the blank abstract noun from the word 'argue')

Q IV A) Read the following extract of the poem and do the activities : (5)

2) State whether the following statement are 'True' or 'False' : (2)

a) At last the bird flew beyond the sky.
b) The bird knows how the world has been made.

One day I fluttered from the nest,
To see what I could find.
I said, "The world is made of leaves;
I have been very blind."

At last I flow beyond the tree,
And saw the sky so blue;
Now, how the world is really made
I cannot tell-can you?

2) What did the bird say about the world? (1)
3) Why did the bird flutter from the nest one day? (1)
4) Find two pairs of rhyming words from the poem. (1)

Q. IV (B) Read the extract of the poem and do the activities : (5)

1) Match the columns : (1)

A	**B**
a) flash	1) edge
b) brink	2) to be in small group, close together
	3) go quickly

In our garden we have made
Such a pretty little pool,
Lined with pebbles neatly laid,
Filled with water clean and cool.

When the sun shines warm and high
Robins cluster round its brink,
Never one comes flying by
But will flutter down to drink.

Then they splash and splash and splash,
Spattering little showers bright
All around, till off they flash
Singing sweetly their delight.

2) Write the antonym for : high (1)
3) Find rhyming words from the second stanza. (1)
4) Describe the pool. (2)

Writing skills.

Q.V (A) Write a paragraph on any one of the following topics : **(5)**

1) A rainy day
2) My school
3) Mahatma Gandhi

Q.V (B) Expansion of idea (Any one) **(5)**

1) Look before you leap
2) All that glitters is not gold
3) Better late than never

Q.V (C) Write a letter to your uncle thanking him / her for a birthday gift. **(5)**

OR

Write a letter to your mother, telling her how you are spending your holidays at your uncle's house.

Q.V (D) You are the monitor of your class. Write a notice about the 'Inter-house Debate Competition' to be held in your school for the students of Class V. **(5)**

All the best

Thakur Educational Trust's (Regd.)

THAKUR VIDYA MANDIR HIGH SCHOOL & JUNIOR COLLEGE

I Term Re-examination Paper 2016-2017

Std: V **Sub. : Mathematics** **Marks :** 80

Date : 06/10/2016 **Duration :** 2 hrs. 45 min.

Q. I.A] Define the following. **(5)**

1) Perpendicular lines
2) Unlike fractions
3) Prime numbers
4) Improper fractions
5) Obtuse angle

B] Solve. (any 5) **(5)**

1) Add : $\frac{2}{7} + \frac{4}{7}$

2) Subtract : $\frac{29}{30} - \frac{21}{30}$

3) 100000 + 20000 + 3000 + 300 + 10 + 0 (write the number)

4) 3, 8, 9, 2, 4 (write the greatest 5 digit number using the given digits only once)

5) 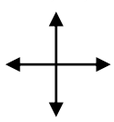 (write 'parallel' or 'perpendicular' lines for appropriate pairs & lines)

6) L (Write the international numeral)

Q. II. Solve the following. (Any 7) **(14)**

1) Add : 48628 + 37024
2) Subtract : 703156 – 203841
3) Convert into like fractions : $\frac{2}{4}, \frac{3}{12}$
4) Find all the factors of the following numbers :
   a) 35 b) 18
5) Write 4 numbers between 10 to 50 which are multiples of 10.
6) Write in figures :
   a) Four lakh seventy thousand and one hundred
   b) Thirty six lakh fourteen thousand five hundred and fifteen
7) Draw an angle of 70° and label it.
8) Draw & explain parallel lines with the help of a diagram.

Q. III. Solve the following. (Any 5) **(15)**

1) Compare the fractions : $\frac{4}{5}$ *and* $\frac{2}{7}$
2) Multiply : 23408 x 124

Contd….2/-

3) Divide : $75604 \div 12$
4) Simplify : $37{,}20{,}753 + 14{,}70{,}543 - 682193$

5) Write the correct number in the boxes.

a) $\frac{5}{8} = \frac{\square}{16}$ b) $\frac{2}{\square} = \frac{18}{36}$ c) $\frac{3}{5} = \frac{\square}{25}$

6) Cost of a wall unit is ₹ 93,400 and that of a dining table is ₹ 28975. What is the total cost of both ?

Q. IV. Solve the following. (Any 4) **(16)**

1) Complete the table :

International numerals	17	☐	24	☐
Roman numerals	☐	VII	☐	XIV

Q. IV. Solve the following. (Any 4)

2) a) measure the following angles and write their measures.

(i)

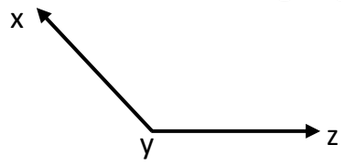

(ii)

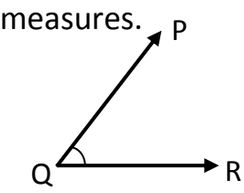

b) Draw & define right angle.

3) a) Add : $\frac{4}{6} + \frac{8}{12}$ b) Subtract : $\frac{6}{10} - \frac{5}{20}$

4)

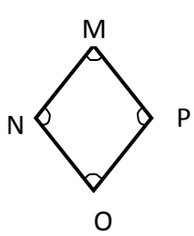

Write the letter names of all the angles in the given figure.

1) _____
2) _____
3) _____
4) _____

5) To build a school, cement of ₹ 45,21,306, iron of ₹ 30,23, 215 and Remaining amount was used for wood. If total amount required to build a school was ₹ 98,96,125. How much amount was spent on wood?

Contd....3/-

Q. V. Solve the following. (Any 5) **(25)**

Q.1) Write the place name and the place value of each digit in the following

number : 64,485

Digit	Place Name	Place Value
6		
4		
4		
8		
5		

Q.2) Fill in the blanks in the table below.

Devnagari numerals	International numerals	Number written in words
a) ९२,५४१	_____	_____
b) _____	_____	Twelve thousand six hundred thirty one
b) ६२,०४३	_____	Sixty two thousand & forty three

Q.3) Fill in the blanks.

14 x 6 = _____ 12 x 5 = _____
17 x 4 = _____ 13 x 8 = _____
7 x 9 = _____ 16 x 7 = _____
14 x 3 = _____ 18 x 2 = _____
15 x 2 = _____ 8 x 7 = _____

Q.4) a) Write the correct numbers out of the numbers 5604, 7400, 6385, 5010, 4530, 9287, 29086, 85402

i) The numbers divisible by 10 - _____
ii) The numbers divisible by 5 - _____
iii) The numbers divisible by 2 - _____

c) Write all the numbers from 1 to 10 using Roman numerals.

Q.5) a) Complete the following table.

Diagram	Name of the angle	Vertex	Arms of an angle
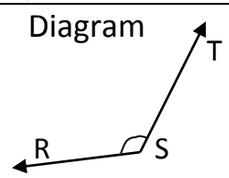			

b) Write the composite numbers between 31-40.

Q.6) An amount of ₹ 278 each was collected from 52 families for Ganpati decoration. If ₹16,390 were spent for the decoration, what is the amount left over ?

*** **<u>All the Best</u>** ****

Thakur Educational Trust's (Regd.)

THAKUR VIDYA MANDIR HIGH SCHOOL & JUNIOR COLLEGE

I Term Examination Paper 2016-2017

Std: V **Sub. : Mathematics** **Marks :** 80

Date : 29/09/2016 **Duration :** 2 hrs. 45 min.

Q. I.A] Define the following. **(5)**

6) Parallel lines
7) Like fractions
8) Co-prime numbers
9) Improper fractions
10) Obtuse angle

B] Solve. (any 5) **(5)**

9) Add : $\frac{4}{17} + \frac{9}{17}$

10) Subtract : $\frac{29}{63} - \frac{11}{63}$

11) 500000 + 20000 + 4000 + 300 + 10 + 0 (write the number)

12) 0, 8, 9, 2, 4 (write the greatest 5 digit number using the given digits only once)

13) 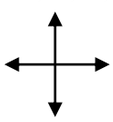 (write 'parallel' or 'perpendicular' lines for appropriate pairs & lines)

14) C (Write the international numeral)

Q. II. Solve the following. (Any 7) **(14)**

1) Add : 48628 + 37024
2) Subtract : 703156 – 203841
3) Convert into like fractions : $\frac{1}{4}, \frac{2}{12}$
4) Find all the factors of the following numbers :
   a) 25 b) 18
5) Write 4 numbers between 50 to 100 which are multiples of 10.
6) Write in figures :
   a) Nine lakh seventy thousand and one hundred
   b) Thirty six lakh eleven thousand five hundred and fifteen
15) Draw an angle of $70°$ and label it.
16) Draw & explain perpendicular with the help of a diagram.

Q. III. Solve the following. (Any 5) **(15)**

1) Compare the fractions : $\frac{4}{5}$ *and* $\frac{2}{7}$
2) Multiply : 23008×224

Contd….2/-

3) Divide : $75604 \div 21$
4) Simplify : $37{,}20{,}753 - 14{,}70{,}543 + 682193$
5) Write the correct number in the boxes.

c) $\frac{5}{8} = \frac{\square}{16}$ b) $\frac{2}{\square} = \frac{18}{36}$ c) $\frac{3}{5} = \frac{\square}{25}$

6) Cost of a car is ₹ 40,73,400 and that of a bike is ₹ 48975. What is the total cost of both the vehicles?

Q. IV. Solve the following. (Any 4) **(16)**

5) Complete the table :

International numerals	17	☐	24	☐
Roman numerals	☐	VII	☐	XIV

Q. IV. Solve the following. (Any 4)

6) a) measure the following angles and write their measures.

(ii)

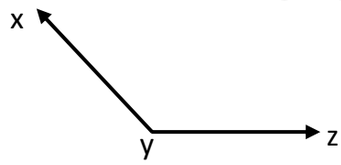

(ii)

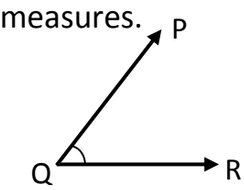

b) Draw & define right angle.

7) a) Add : $\frac{4}{6} + \frac{8}{12}$ b) Subtract : $\frac{6}{10} - \frac{5}{20}$

8)

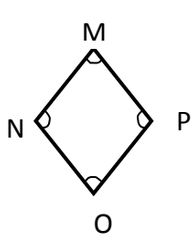

Write the letter names of all the angles in the given figure.

5) _____
6) _____
7) _____
8) _____

9) Out of 73,600, Sheela gave ₹ 29,700 to her mother and ₹ 12,950 to her father. How much money is left with her ?

Contd....3/-

Q. V. Solve the following. (Any 5) **(25)**

Q.1) Write the place name and the place value of each digit in the following number : 63,485

Digit	Place Name	Place Value
6		
3		
4		
8		
5		

Q.2) Fill in the blanks in the table below.

Devnagari numerals	International numerals	Number written in words
a) ६२,५४९	_____	_____
b) _____	_____	Twelve thousand six hundred thirty one
d) ४२,०४०	_____	Forty two thousand & forty

Q.3) Fill in the blanks.

13 x 6 = _____ 17 x 5 = _____
19 x 4 = _____ 12 x 8 = _____
7 x 9 = _____ 16 x 7 = _____
14 x 3 = _____ 18 x 2 = _____
15 x 2 = _____ 8 x 7 = _____

Q.4) a) Write the correct numbers out of the numbers 5604, 7400, 6385, 5010, 4530, 9287, 29086, 85402

i) The numbers divisible by 10 - _____
ii) The numbers divisible by 5 - _____
iii) The numbers divisible by 2 - _____

c) Write all the numbers from 1 to 10 using Roman numerals.

Q.5) a) Complete the following table.

Diagram	Name of the angle	Vertex	Arms of an angle
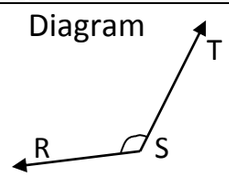			

c) Write the composite numbers between 31-40.

Q.6) An amount of ₹ 938 each was collected from 62 families for Ganpati decoration. If ₹16,390 were spent for the decoration, what is the amount left over ?

*** **<u>All the Best</u>** ****

Thakur Educational Trust's (Regd)
THAKUR VIDYA MANDIR HIGH SCHOOL & JUNIOR COLLEGE
I Terminal Re-examination 2016-17
Subject: EVS - I

Std:V **Marks: 48**
Date: 04.10.2016 **Time : 2 hrs.**

QIA) Fill in the blanks: (6)

_____ are the main support for every food chain.
2) _____ persons are respected by everyone.
3) It is important to be able to identify _____ in our civic life.
4 Areawise, _____ is the largest state of India.
5) Each school has its own unique _____.
6) Homeless is a _____ problem.

QIB) Match the column: (4)

A	B
1) full moon	a) moon is not visible
2) diversity	b) is our strength
3) honesty	c) enriches social life
4) new moon	d) a complete round moon
5) caste discrimination	e) rising & setting of the sun
6) Law of nature	f) social custom
7) New York	g) International Peace Day
8) 21st September	h) headquarters of the U.N.

QIC) Write whether the following statements are True or False. If false, rewrite them after correcting : (6)

1) The earth rotates from east to west.
2) Micro organisms form a part of the environment.
3) We should not turn a blind eye towards problems in civic life.
4) We must not use the public facilities responsibly.
5) Water bodies are coloured yellow in a map.
6) Energy is the capacity to do work.

D) Distinguish between stars and planets (2)

QIIA) Name the following : (6)

1) The nearest star to the earth.
2) The motion of the earth around itself.
3) Any one cycle in the environment.
4) Any one public service.
5) The highest peak in the Sahyadri mountains in Maharashtra.
6) A method using information obtained through man-made satellites to show the landforms.

QIIB) What is meant by each of the following terms? (3)

1) A leap year
2) Gender equality
3) A valley

QIIC) Give reasons: (any 2) (4)

1) Equality is the basis of law.
2) We find differences in houses.
3) Men and women must get equal opportunities to make progress .

QIID) Answer in one sentence : (any 5) (5)

1) What is space?
2) How do the players improve their performance in a team game?
3) Who helps us in learning?
4) For what purpose are the physical maps used?
5) What are the types of pollution that can be observed at a construction site?
6) What are the two parts of the earth made by the equator?
7) Write the names of the envelopes of the earth.

QIIIA) Answer in brief: (any 3) (6)

1) What substance in the soil are useful for the growth of plants?
2) What are the advantages of following the rules?
3) State the advantages of peace.
4) Which unjust customs have been banned by law?

QIIIB) Draw a labelled diagram showing water cycle : (4)

QIII C) Mark the following states and their capitals on the map provided : (2)

1) Maharashtra
2) Jammu and Kashmir

ALL THE BEST

Thakur Educational Trust's (Regd)
THAKUR VIDYA MANDIR HIGH SCHOOL & JUNIOR COLLEGE
I Terminal Examination 2016-17
Subject: EVS - I

Std:V **Marks: 48**

Date: 27.09.2016 **Time : 2 hrs.**

QIA) Fill in the blanks: (6)

1) Environmental Science studies _____ between living and non-living things.
2) Diversity _____ our social life.
3) Problems can be solved with _____ from everyone.
4) We must use the public facilities _____.
5) Areawise, Maharashtra is the _____largest state of India.
6) Wind energy is _____ source of energy.

QIB) Match the column: (4)

A	B
1) earth's axis	a) New York
2) equality	b) phases of the moon
3) poverty	c) International Peace Day
4) headquarters of U.N.	d) is our strength
5) 21st September	e) preserved through tolerance
6) changing shapes of the moon	f) inclined
7) honesty	g) basis of rules
8) diversity	h) obstacle in our society

QIC) Write whether the following statements are True or False. If false, rewrite them after correcting : (6)

1) We do not see the moon in the sky on a new moon day.
2) Plants use oxygen to prepare their food .
3) Each school has its own unique identity.
4) Mohalla committees in the villages help to solve disputes.
5) In ancient times, maps were mainly used during wars.
6) The burning of fuels lead to noise pollution.

D) Distinguish between stars and planets (2)

QIIA) Name the following : (6)

1) I am the nearest star to the earth.
2) The motion of the earth around the sun.
3) The main support of all food chains.
4) Any one important public service.
5) The most modern method used to show the landforms.
6) The smallest state in India.

QIIB) What is meant by each of the following terms? (3)

1) Lunar month
2) Tolerance
3) A valley

QIIC) Give reasons: (any 2) (4)

1) There is large scale poverty and illiteracy in India.
2) We find differences in houses.
3) Tolerance has special significance in our country.

QIID) Answer in one sentence : (any 5) (5)

1) What is an orbit?
2) What is gender equality?
3) Who can lend a helping hand in the development of a school?
4) What are the landforms?
5) Which types of problems arise due to heavy use of natural resources to build houses?
6) What is the equator?
7) What is a glacier?

QIIIA) Answer in brief: (any 3) (6)

1) How do microorganisms maintain the environmental balance?
2) Which unjust customs have been banned by law?
3) What is meant by ‘ biosphere’ ?
4) What are the adverse effects of constant disputes?

QIIIB) Draw a labelled diagram showing water cycle : (4)

QIII C) Mark the following states and their capitals on the map provided : (2)

1) Maharashtra
2) Jammu and Kashmir

ALL THE BEST

Thakur Educational Trust's (Regd)
THAKUR VIDYA MANDIR HIGH SCHOOL & JUNIOR COLLEGE
I Terminal Re-examination 2016-17
Subject: EVS - II

Std: V **Marks: 32**

Date: 10.10.2016 **Time : 2 hrs.**

QI A. Fill in the blanks : (4)

1) To commemorate his coronation in 1674, Chhatrapati _____ Maharaj, had started the 'Rajyabhishek Shakha'.
2) The surface of the earth took about _____ crore years to cool down.
3) A new species is more _____ than the original one.
4) _____ is a science that studies heredity.

B. State whether the following statements are true or false : (4)

1) History helps us to understand the events which will occur in future.
2) In Europe, Homo sapiens is also known as 'Cro-Magnon Man.'
3) The Parsi community in India uses the Shahenshahi Era.
4) The first scientist to give us a systematic explanation of the concept of evolution was Louis Leakey.

C. Match the pairs : (4)

A	B
1) A scientific method	i) African continent
2) Unicellular organism	ii) Carbon-14 analysis
3) Rock cut caves	iii) protozoa
4) First human species	iv) material source

QII A. Answer the following questions in one sentence each : (4)

1) India's independence is the consequent result of which action ?
2) What is the customary practice to start a new era ?
3) What is the meaning of evolution ?
4) Why did Louis Leakey name the species that he had discovered in Africa as Home habilis ?

B. Answer the following questions in brief : (6)

1) Write any two characteristics of animals.
2) Write about 'Rajyabhishek Shaka'.
3) Why is History considered to be a scientific discipline ?

QIII A. Give reasons for the following statements : (4)

1) Human beings (Homo Sapiens) could produce subtle and various types of sounds .
2) The species of dinosaurs, which were enormous in size, suddenly became extinct.

B. Write short notes on the following : **(6)**

1) Physical characteristics of Homo habilis
2) Write about mammal
3) Benefits of history

All the best

ठाकुर विद्या मंदिर हायस्कूल एण्ड ज्युनियर कॉलेज

प्रथम सत्र परीक्षा – **2016.17**

विषय – हिन्दी | अंक – 80

दिनांक : **30.09.2016** | कक्षा – पाँचवी | समय : **2** घंटे **45** मिनट

प्र. 1 पठित गद्यांश के आधार पर नीचे दिए गए प्रश्नों के उत्तर लिखिए : **8**

आजकल नई तकनीक आ गई है। इस तकनीक में लोग सडक सीमेंट से बनाने लगे हैं। अपना यह नया रूप बहुत अच्छा लगता है। दुख उस समय होता है जब लोग गंदा कर देते हैं। लोग पान खाते हैं। बिना सोचे–समझे जहाँ जी में आया मुझ पर थूक देते हैं। लोग जगह–जगह मुझे खोदकर गड्ढे बना देते हैं। इससे मेरे शरीर पर घाव हो जाते हैं। गड्ढो के कारण अनेक दुर्घटनाएँ होती है।

प्र I निम्नलिखित प्रश्नों के उत्तर एक – एक पूर्ण वाक्य में लिखिए ।

अ) नई तकनीक में लोग सडक किससे बनाने लगे हैं ? 1

ब) सडक को दुख कब होता है ? 1

स) गड्ढों के कारण क्या–क्या होता है ? 1

प्र II. रिक्त स्थानों की पूर्ति कीजिए :

अ) आजकल नई _____ आ गई है। 1

ब) लोग जगह–जगह मुझे खोदकर _____ बना देते हैं। 1

स) यह नया रूप बहुत _____ लगता है। 1

द) लोग जहाँ जी में आया मुझ पर _____ देते हैं। 1

प्र III सही विधान के सामने [√] का और गलत विधान के सामने [X] का चिह्न लगाओ। **1**

अ) सडक को अपना नया स्वरूप गंदा लगता है। [ ]

ब) आजकल सडक मिट्टी से बनाई जा रही है। [ ]

प्र. 2.अ] निम्नलिखित प्रश्नों के उत्तर एक – एक पूर्ण वाक्य में लिखिए । **5**

1) कर्मवीर को राज्य का नया मंत्री क्यों चुना गया ?

2) पेटूराम ने कितने केले मँगवाए ?

3) खेत की खुदाई करने पर क्या नहीं मिला ?

4) कल किसका जन्मदिन है ?

5) सडक देश में क्या लाना चाहती है ?

ब] रिक्त स्थानों की पूर्ति कीजिए : **5**

1) आज से_____ राज्य के नए मंत्री होंगे।

2) पेटूराम एक_____ सेब खाएँगे।

3) जीवन में_____ के बिना कुछ भी संभव नही है।

4) सडक जहाँ जाती है, वह_____ विकसित हो जाता है।

5) पेटूराम उपवास में_____ नही खाते।

स] नीचे दिए गए पर्यायो में से सही उत्तर चुनकर वाक्य पूर्ण कीजिए । **5**

1) कर्मवीर ने विनम्रता से .....

क] रूपये लेने से मना कर दिया।
ख] प्रश्न का उत्तर दिया।
ग] अपना परिचय दिया।

2) रामदीन बेटों के .....

क] झगडालूपन से परेशान था।
ख] कायरपन से परेशान था।
ग] अल्हडपन से परेशान था।

3) विहंग के पिताजी .....

क] अच्छी बहस करते हैं ।
ख] मजेदार चुटकुले सुनाते हैं ।
ग] न्यायालय के किस्से सुनाते हैं ।

4) सडक सबको .....

क] आगे बढना सिखाती है ।
ख] रास्ता दिखाना चाहती है।
ग] प्रेम से रहना सिखाती है।

5) वह व्यक्ति कोई और नहीं, बल्कि स्वयं .....

क] राजा मंगलसेन थे ।
ख] मंत्री जगतराम थे।
ग] नवयुवक उम्मीदवार था।

द] निम्नलिखित वाक्य किसने – किससे कहे है ? **2**

1) "तुम सब जरूर आना।"

2) "मैं छतरी तालाब के सामने रहता हूँ।"

ल] सही विधान के सामने [√] का और गलत विधान के सामने [x] का चिह्न लगाओ। **1**

अ) चारों भाइयों ने हरिनाथ की सलाह नही मानी। [ ]

ब) लोग अपनी जरूरत के अनुसार सडक बनाते है। [ ]

प्र 3. पठित कविता के आधार पर प्रश्नों के उत्तर दीजिए । **8**

नहीं काटना मुझको तुम,
मैं इतने सुख दे देता।
सूरज की किरणों से मिलकर,
हवा शुद्ध कर देता।

सूरज, तारे, धरती चाँद की,
जब तक चले कहानी।
हमेशा सबको सुख देने की,
है मैने मन में ठानी।

प्र I अ] निम्नलिखित प्रश्नों के उत्तर एक – एक पूर्ण वाक्य में लिखिए ।

1) नीम का पेड क्यों नही काटना चाहिए ? 1
2) नीम सूरज की किरणों से मिलकर क्या कर देती है ? 1

ब] रिक्त स्थानों की पूर्ति कीजिए :

1) _____ तारे _____ चाँद की जब तक चले कहानी। 1

2) नही _____ मुझको तुम, मैं इतने _____ दे देता। 1

स] समानार्थी शब्द लिखिए। **2**

1) धरती – 2) चाँद –

द] विरूद्धार्थी शब्द लिखिए। (कोई तीन) **2**

1) सुख x 2) शुद्ध x

प्र. 4. अ] निम्नलिखित प्रश्नों के उत्तर एक – एक पूर्ण वाक्य में लिखिए । **6**

1) अंत में बूँदे किसमें मिल जाती है ?
2) पुरवाई के रथ पर चढकर कौन इठलाती हैं ?
3) बरसात की बूँदे कैसे गाती हैं ?
4) नीम की सूखी पत्तियाँ किसे सुरक्षित रखती है ?
5) नीम अपने आप को क्या मानता है ?
6) नीम के पेड की छाया कैसी होती है ?

ब] रिक्त स्थानों की पूर्ति कीजिए : 6

1) गरमी से तपते लोगों को, _____
पहुँचाती बूँदें।

2 मेंढक, मोर, पपीहे, कोयल, सबका मन
_____ बूँदें।

3) _____ से नालो, नदियो में, सागर में मिल जाती बूँदें।

4) खेतों, बागों, मैदानों में _____ फैलातीं बूँदे।

5) हमेशा सबको _____ देने की, है मैंने मन में ठानी।

6) सूखी पत्ती के _____ से मक्खी–मच्छर दूर भगा लो।

स]] नीचे दिए गए पर्यायो में से सही उत्तर चुनकर वाक्य पूर्ण कीजिए । **2**

1) जो भी नीम के पेड के नीचे आता है .....

क] उसकी तबियत ठीक हो जाती है।
ख] उसकी थकान मिट जाती है।
ग] उसकी पीडा दूर हो जाती है।

2) नीम का पेड अपने आप को .....

क] जादूगर नहीं मानता।
ख] पेडों का राजा नहीं मानता।
ग] वैद्य–हकीम नहीं मानता।

प्र. 5.अ] समानार्थी शब्द लिखिए। (कोई तीन) **3**

1) पपीहा 2) चयन 3) पेड 4) उपवास

ब] विरूद्धार्थी शब्द लिखिए। (कोई तीन) **3**

1) धरती 2) योग्य 3) आधा 4) संभव

स] वचन बदलिए । (कोई तीन) **3**

1) सेना 2) साडी 3) लडका 4) नदी

द] लिंग बदलिए । (कोई तीन) **3**

1) भतीजा 2) बालक 3) गायक 4) सुनार

ल] रेखांकित संज्ञा के प्रकार लिखिए। (कोई तीन) 3

1) कोयल की बोली में मिठास है।
2) गंगा एक पवित्र नदी है।
3) मैने विद्यालय जाने के लिए किताबें रखी।
4) ताजमहल अपनी सुंदरता के लिए प्रसिध्द है।

क] रेखांकित सर्वनाम के प्रकार लिखिए। (कोई तीन) 3

1) यह मेरा घर है।
2) वह आपके लिए कुछ लाया था।
3) हम पत्र लिखते हैं।
4) किसी ने मेरी कलम तोड दी।

प्र. 6. अपठित गद्यखंण्ड के आधार पर दिए गए प्रश्नों के उत्तर लिखिए। **6**

राजपुर गाँव में मोहन नाई रहता था। गाँव के लोगों के बाल काटकर व हजामत बनाकर अपना गुजारा करता था। कडी मेहनत के बावजूद मोहन की जिंदगी गरीबी मे कट रही थी।

एक दिन उसे एक मुर्गी मिली। वह उसे लेकर घर आया और उसे आँगन में रखकर सो गया। दूसरे दिन जब उसकी नींद खुली तो उसने देखा कि आँगन में मुर्गी के पास एक सोने का अंडा पडा था। अब रोज मुर्गी एक सोने का अंडा देने लगी। थोडे ही दिनों में वह बहुत अमीर बन गया।

धीरे–धीरे वह लालची बन गया। उसने सोचा, "अगर पेट काटकर मैं सारे अंडे निकाल लूँ, तो एक दिन में करोडपति बन जाऊँगा।" यह सोंचकर उसने मुर्गी का पेट काट डाला। परंतु सिवाय खून के उसे कुछ न मिला। नाई बहुत पछताया।

प्रश्न – अ) उपरोक्त गद्यांश के आधार पर नीचे दिए गए प्रश्नों के उत्तर लिखिए।

1) नाई का नाम क्या था ?
2) नाई की जिंदगी कैसे कट रही थी ?
3) मुर्गी क्या देती थी ?
4) नाई ने क्या सोंचकर मुर्गी का पेट काट डाला ?
5) इस कहानी से क्या सीख मिलती है ?

ब) कहानी में आए दो जातिवाचक संज्ञा शब्द लिखिए।

प्र. 7. निम्नलिखित विषयों में से किसी एक विषय पर आठ – दस पंक्तियों में निबंध लिखिए। **8**

1) मेरा प्रिय फूल।
2) मेरी पाठशाला।
3) मेरा प्रिय पालतू जानवर।

शुभकामनाएँ

ठाकुर विदया मंदिर हायस्कूल ॲण्ड ज्युनियर कॉलेज

प्रथम सत्र परीक्षा – **2016-17**

विषय – मराठी | गुण – **80**

दिनांक : **28 .09 . 2016** | इयत्ता – पाचवी | वेळ – **2** तास **45** मि.

प्र. 1ला. अ) खालील उतारा वाचून प्रश्नांची उत्तरे लिहा

मिनूला खूप आनंद झाला. तिने मोराला विचारले, "मला बदक कोठे भेटेल ?" मोराने बदकाचा पत्ता सांगितला. त्याचे आभार मानून मिनू पळतच नदीवर आली. नदीकिनारी दाट झाडी होती. तिने बदकाला हाक मारली.

बदक झाडीतून बाहेर आले. मिनूने. त्याच्या समोर हातातील पिसे धरली आणि म्हणाली, " ही तुझी पिसं मला सापडली आहेत. मी तुला शोधत होते. ही घे तुझी पिसं."

प्रश्न :

क) खालील प्रश्नांची एका वाक्यात उत्तरे लिहा. 2

1) बदकाचा पत्ता कोणी सांगितला ?
2) बदक कोठे रहात होते ?

ख) कोण कोणास म्हणाले, ते लिहा . **2**

1) " मला बदक कोठे भेटेल ?"
2) " ही तुझी पिसं मला सापडली आहेत "

ग) रिकाम्या जागा भरा. **2**

1) _____ दाट झाडी होती.
2) बदक _____ बाहेर आले.

आ) खालील संवाद वाचून प्रश्नांची उत्तरे लिहा.

दिनूची आई आजारी होती. तो स्वयंपाकघरात आईसाठी चहा करत होता. दारावरची बेल वाजली. त्याने दार उघडले, तर समोर त्याची वर्गमैत्रीण फातिमा उभी होती. त्याने तिला घरात बोलावले.

दिनू : फातिमा ये बस.
फातिमा : दिनू, तू काय करतोस ?
दिनू :– आईसाठी चहा करतोय. तुझ्यासाठीही करू का ?
फातिमा :– नको, मी चहा घेत नाही. काय रे! एक कप चहा करण्यासाठी एवढं मोठं पातेलं ?
दिनू :– काय बिघडलं ?
फातिमा :– अरे, छोटं पातेल घेतलं असतंस, तर पाणी लवकर उकळलं असतं.
दिनू :– हे माझ्या लक्षातच आलं नाही.
फातिमा :– अरे, छोटया पातेल्यामुळें चहा लवकर झाला असता आणि हो! इंधनाची म्हणजे गॅसचीही बचत झाली असती. समजलं ?
दिनू :– समजलं. समजलं आणि लक्षातही आलं. दिनूने चहा कपात ओतला आणि आईला नेऊन दिला.

प्रश्न :

क) खालील प्रश्नांची एका वाक्यात उत्तरे लिहा. **5**

1) कोणाची आई आजारी होती ?
2) दिनूला कशाचे महत्त्व पटले ?
3) दिनूच्या वर्गमैत्रिणीचे नाव काय होते ?
4) दिनूने छोटं पातेलं घेतलं असत तर काय झाले असते ?
5) वरील संवाद कोठे झाला ?

ख) कोण कोणास म्हणाले, ते लिहा. **2**

1) "आईसाठी चहा करतोय."
2) "एक कप चहासाठी एवढं मोठं पातेलं ?"

इ) खालील उतारा वाचून प्रश्नांची उत्तरे लिहा

तिचे लक्ष घडयाळाकडे गेले. बराच उशीर झाला आहे, असा विचार करतच ती जवळच्या खुर्चीत बसली. हळूहळू तिला पावसावरच्या कविता आठवू लागल्या. ती कविता गुणगुणू लागली.

पावसाचा आवाज कमी झाला अन् मरियाने खिडकी उघडली. बाहेर रिमझिम रिमझिम पाऊस पडतच होता. वाहणा या पाण्याचा खळखळाट हळूहळ कमी झाला आणि थोडयाच वेळात पाऊस थांबला झाडांच्या पानांतून टप्टप् पाणी गळत होते. पानांआड बसलेले पक्षी बाहेर आले. पंखांची फडफड करून त्यांनी पंखावरील पाणी झटकले. मारियाने आकाशाकडे पाहिले. बाहेर लख्ख ऊन पडलेले होते. सगळीकडे कसे स्वच्छ, सुंदर वाटत होते.

प्रश्न :

क) एका वाक्यात उत्तरे लिहा. **4**

1) मारियाला काय आठवू लागले ?
2) पक्ष्यांनी पंखावरील पाणी कसे झटकले ?
3) पानाआंड लपलेले पक्षी केव्हा बाहेर आले ?
4) झाडांच्या पानांतून पाणी कसे गळत होते ?

ख) रिकाम्या जागा भरा. **3**

1) बाहेर _____ ऊन पडलेले होते.
2) वाहणा या पाण्याचा _____ हळूहळू कमी झाला .
3) सगळीकडे कसे _____ , सुंदर वाटत होते.

प्र. 2 रा अ) खालील कविता वाचून प्रश्नांची उत्तरे लिहा.

धो धो पाउस पडला फार
तुडुंब भरला पहा तलाव
सुरू जाहली अमुची नाव
आणिक तुमची डराव डराव !
बटबटीत डोळयांचे ध्यान
विचित्र तुमचे दिसते राव !
सांगा तुमच्या मनात काय ?
ही घ्या छत्री, ही घ्या नाव.
जा, गाठा जा, आपुला गाव
आणि थांबवा डराव डराव !

– ग. ह. पाटील.

प्रश्न :

क) खालील प्रश्नांची एका वाक्यात उत्तरे लिहा. **5**

1) तलाव का भरला ?
2) मुलीने बेडकाला काय दिले ?
3) मुलगी बेडकाला कोठे जायला सांगते ?
4) वरील कवितेचे कवी कोण आहेत ?
5) बेडकाचे ध्यान कसे दिसते ?

ख) कवितेच्या ओळी पूर्ण करा. **1**

बटबटीत .....

..... राव!

आ) खालील कविता वाचून प्रश्नांची उत्तरे लिहा.

सुर्यापासुन रंग घेउया
चंद्रापासुन शांती,
चमचमणा या ता यापासुन
दिव्य घेउया कांती.

फुलापासुनी गंध घेउया
कोकीळाकडुन गाणे,
झुळझुळणा या झ यापासुनी
घेऊ नवे तराणे.
झाडांपासुनी घेऊ सावली
मातीपासुनी जगणे,
गडगडणा या ढगांपासुनी
घेऊ जीवनगाणे

—निलम माणगावे.

प्रश्न :

क) खालील प्रश्नांची एका वाक्यात उत्तरे लिहा. **5**

1) आपणास सूर्यापासून काय घेता येईल ?
2) आपणास शांती कोणापासून घेता येईल ?
3) झ यापासून आपणास काय घेता येईल ?
4) आपणस गंध कोणापासून घेता येईल ?
5) वरील कविता कोणी लिहिली आहे ?

ख) रिकाम्या जागा भरा. **2**

1) चमचमणा या _____

_____ घेउया कांती.

2) _____ ढगांपासुनी

घेऊ _____

आ) खालील कविता वाचून प्रश्नांची उत्तरे लिहा.

सण बैलांचा
आज पोळा,
गोठयातील बैल
न्हाऊ घाला.

मखमली झुली,
रंगीत शिंगे,
कपाळी बांधली
रेशमी बाशिंगे.

ढवळया—पवळया
सजलेधजले
गावभर बघा
मिरवू लागले.

आजच्या दिनी
नाही कामधाम
पुरणपोळी खाऊन
नुसता आराम.

— धोंडीरामसिंह राजपूत

प्रश्न :

क) खालील प्रश्नांची एका वाक्यात उत्तरे लिहा. **5**

1) बैलांना कसे सजवले आहे ?
2) बैलपोळयाच्या दिवशी बैलांना काय खाऊ घालतात ?
3) बैलाच्या कपाळी काय बांधले ?
4) आज कोणता सण आहे ?
5) पोळयाच्या दिवशी बैल काय करतात ?

ख) जोडया लावा. **2**

अ गट	ब गट
1) पोळा	अ) रेशमी
2) झुली	आ) रंगीत
3) बाशिंगे	इ) बैलांचा सण
4) शिंगे	ई) मखमली

प्र ३ रा अ) अशा वेळी काय कराल, ते लिहा. **3**

1) लहान मूल कडेवर घेऊन एक काकू बसमध्ये उभ्या आहेत.
2) तुमच्या घरच्या फोनवर अनोळखी व्यक्तीचा फोन आला.
3) एखादी अनोळखी व्यक्ती तुमच्या घरी पत्ता शोधत आली.

आ) खालील शब्दांना समानार्थी शब्द लिहा. (कोणतेही चार) **4**

1) कुलूप – 2) वृद्ध – 3) सण –

4) प्रभात – 5) नाव – 6) दूर –

इ) खालील शब्दांना विरूद्धार्थी शब्द लिहा. (कोणतेही चार) **4**

1) भिजणे x 2) आनंद x 3) जगणे x

4) समोर x 5) आठवणे x 6) चढणे x

ई) खालील वाक्यप्रचार व त्यांच्या अर्थाच्या योग्य जोडया जुळवा. **5**

अ गट	ब गट
1) निरखून पाहणे	अ) प्रेमाने मिठी मारणे
2) तुडुंब भरणे	आ) जोरजोरात आदळणे
3) न्हाऊ घालणे	इ) खूप जोराचा पाऊस पडणे
4) बिलगणे	ई) अंघोळ घालणे
5) धाड्धाड् आपटणे	उ) हळू आवाजात गाणे
	ऊ) काठोकाठ भरणे
	ए) लक्षपूर्वक पाहणे

प्र. ४था अ) खालील शब्दांपापासून वाक्ये बनवा. (कोणतेही तीन) **3**

1) झाड – 2) सूर्य – 3) पान – 4) पक्षी –

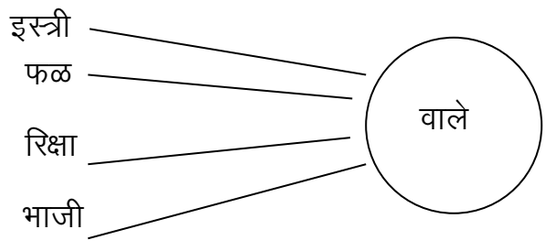

आ) खालील शब्दांना गोलातील शब्द जोडून नवीन शब्द तयार करा. **2**

इ) खालील वाक्यातील नामे ओळखा. **2**

1) रमेश पतंग उडवतो.

2) रिया समोसा खाते.

ई) खालील वाक्यातील सर्वनामे ओळखा. **2**

1) तुला माझी चावी सापडली ?

2) तुंम्ही सगळे माझ्या घरी या.

उ) खालील वाक्यातील विशेषणे ओळखा. **2**

1) राजाला लाल रंग आवडतो.

2) घरामागे हिरवीगार टेकडी आहे.

प्र.5वा. खालील पैकी कोणत्याही एका विषयावर निबंध लिहा. **8**

1) माझा आवडता पक्षी – मोर 2) माझा आवडता सण

3) माझी शाळा 4) माझे बाबा

प्र. 6वा. खालील उतारा वाचून प्रश्नांची उत्तरे लिहा

'आरसा' काचेपासून तयार करतात. आरसा ही एक उपयोगी वस्तू आहे. आरशाचा खूप उपयोग होतो. प्रत्येक घरात आरसा असतो. घरातील आरसा चेहरा पाहण्यासाठी वापरतात. दुकानातील आरसे शोभेसाठी असतात. वाहनांमध्येही आरसा असतो. मागून येणारी वाहने पाहण्यासाठी हा आरसा वापरतात.

आपल्याला आरशात वस्तूचे प्रतिबिंब दिसते. आपला डावा हात आरशात उजवा दिसतो.

प्रश्न :

1) आरसा कशा पासून तयार करतात ? 1
2) आपण घरातील आरसा कशासाठी वापरतो ? 1
3) आरसा शोभेसाठी कोठे वापरतात ? 1
4) वाहनांमध्ये आरसा का वापरतात ? 1
5) आपला डावा हात आरशात कसा दिसतो ? 1

हार्दिक शुभेच्छा